Name _____

Above the Rest

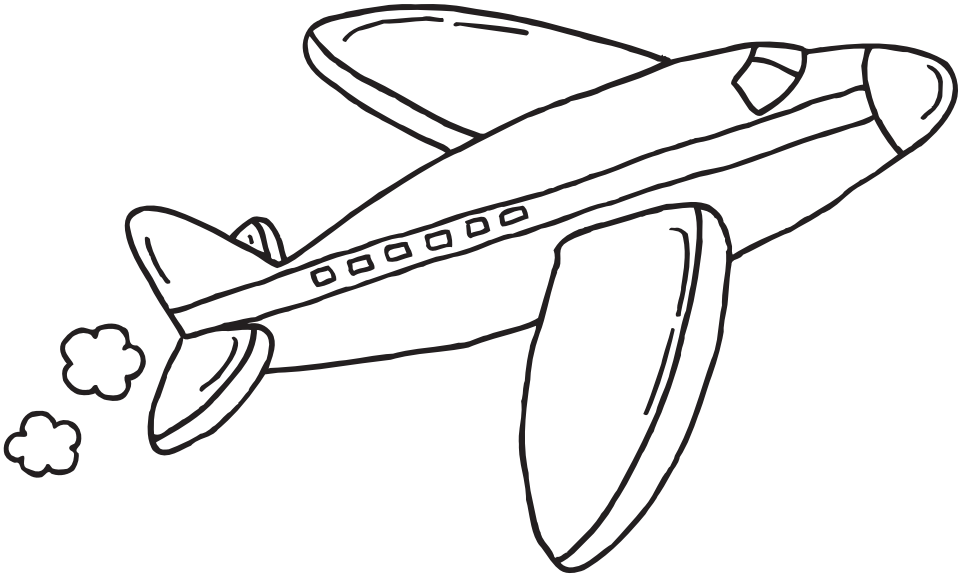

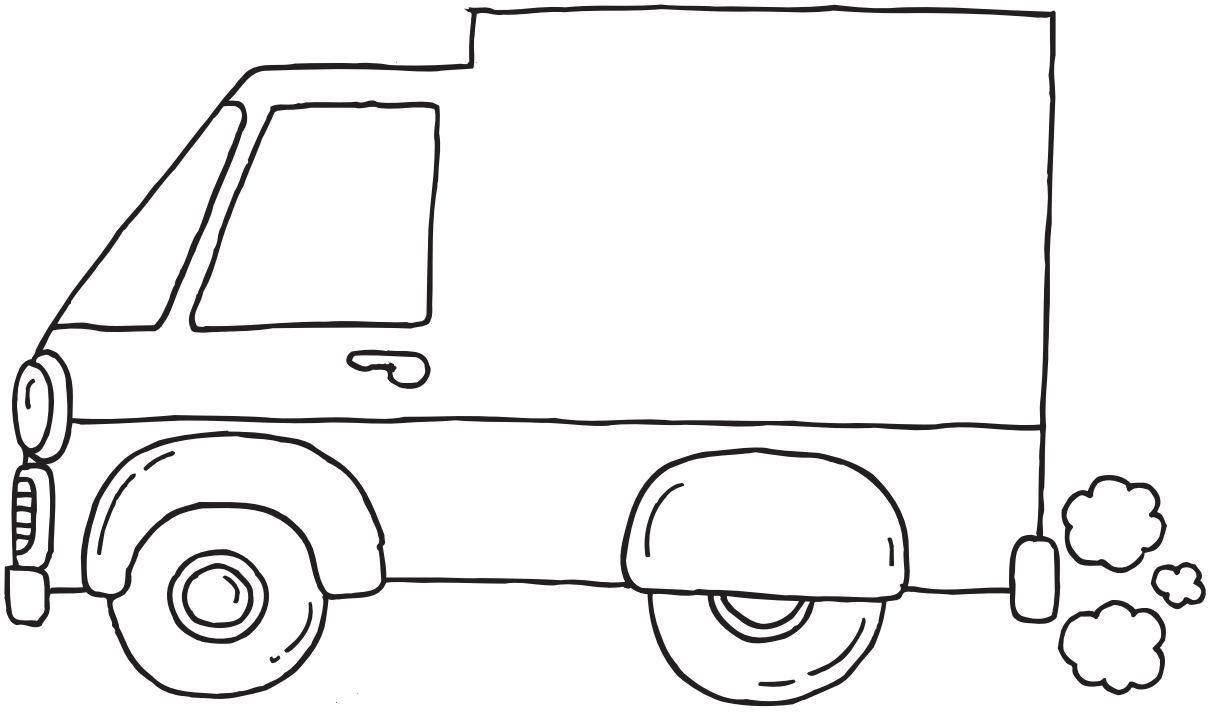

Directions: Color the vehicle below red. Color the vehicle above blue.

Copyright © Houghton Mifflin Company. All rights reserved.

Name _____

Above the Rest

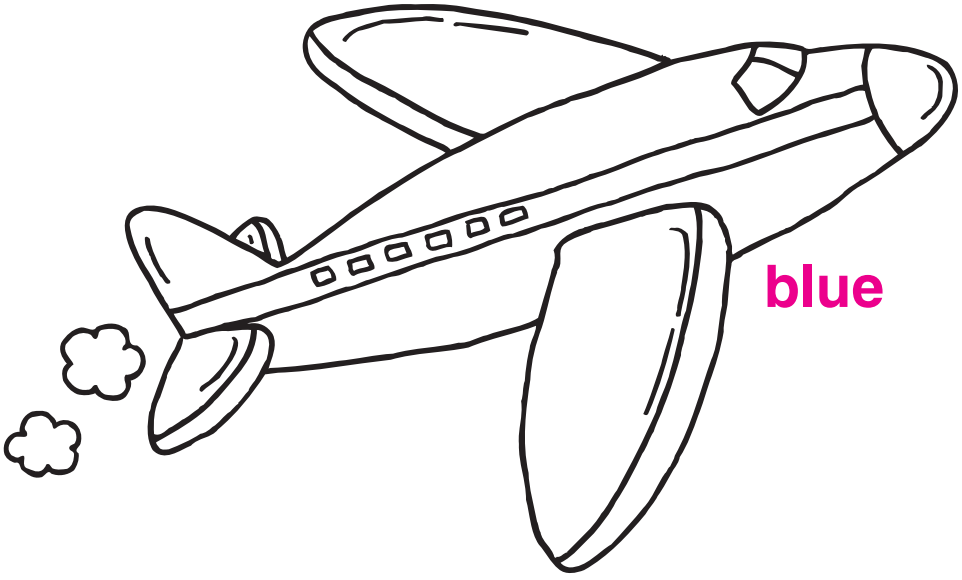

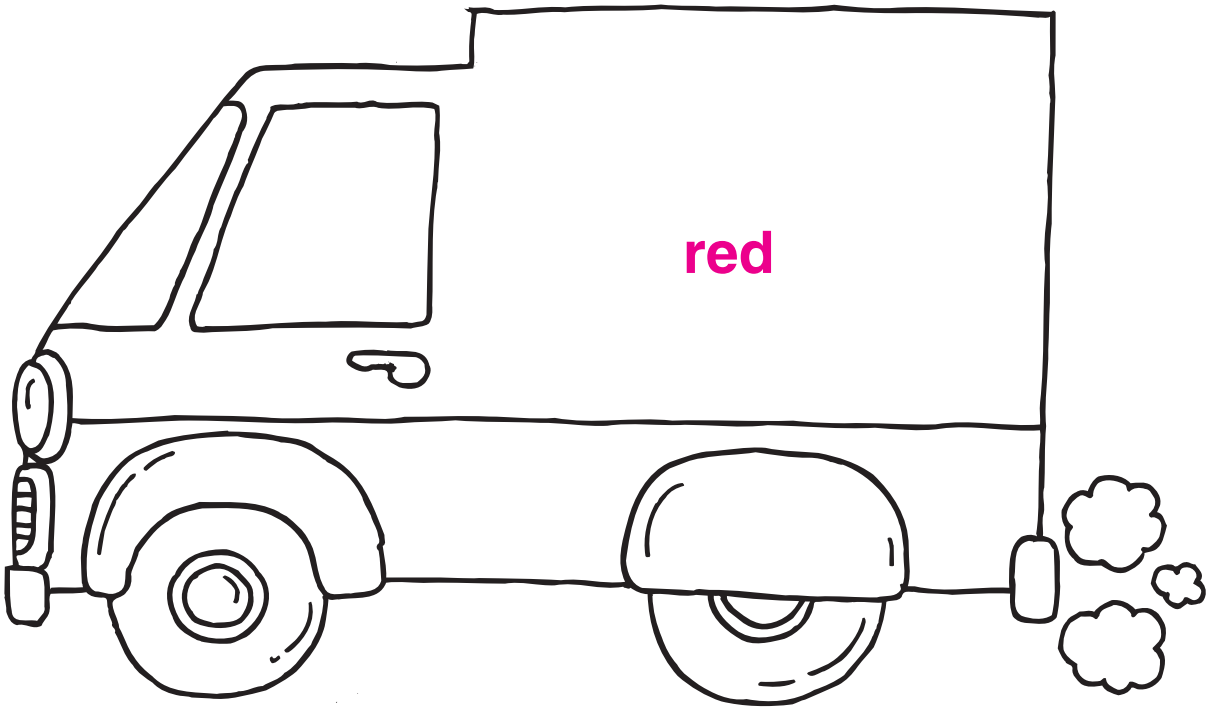

Directions: Color the vehicle below red. Color the vehicle above blue.

Copyright © Houghton Mifflin Company. All rights reserved.