Name _____

Graph This Now

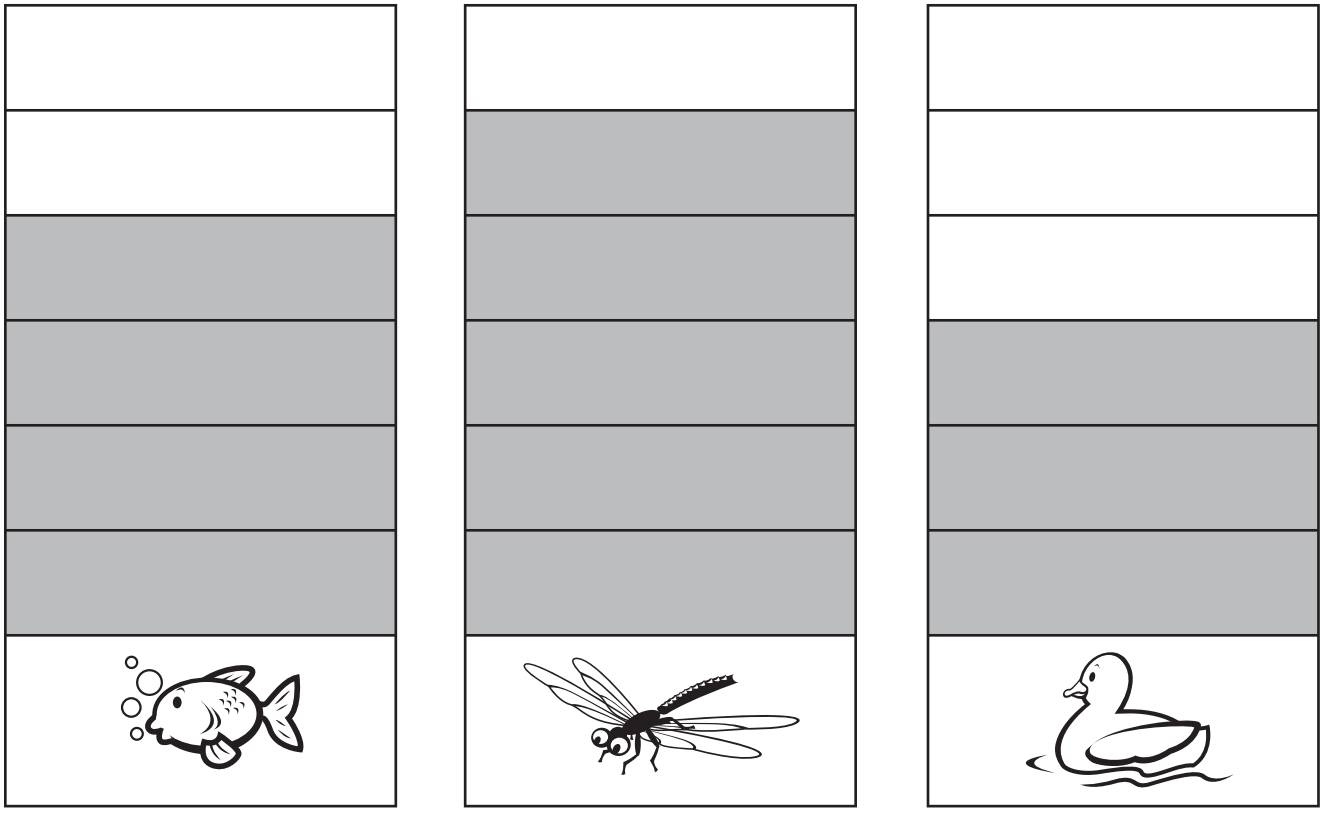

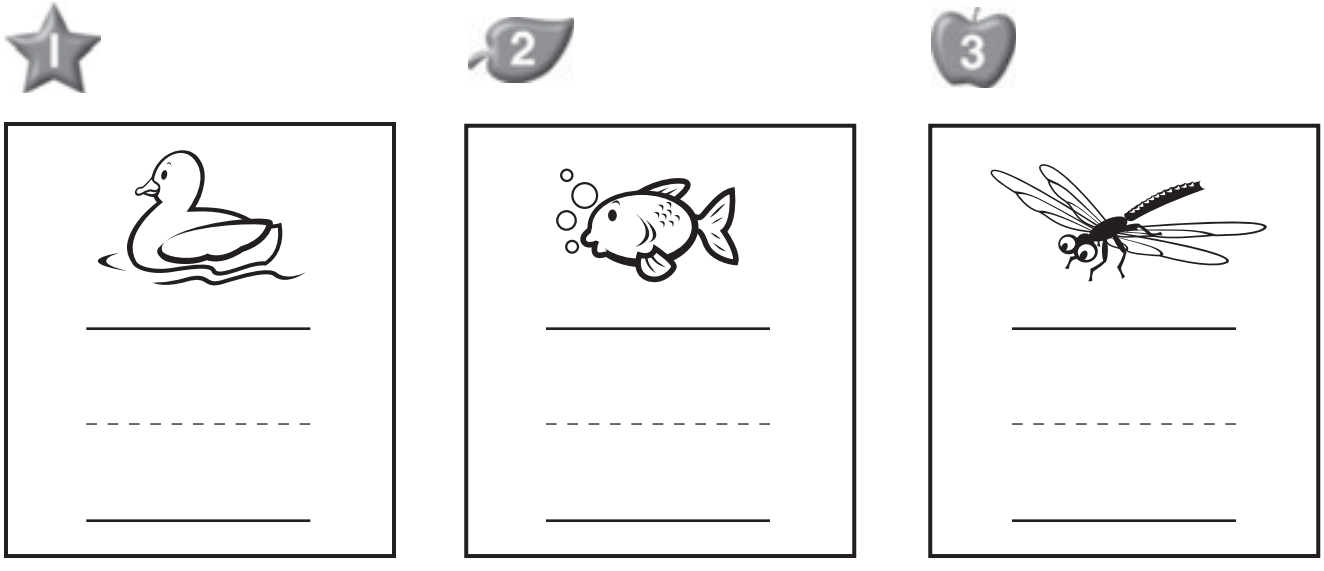

Directions: 1–3 Use the graph. Write the number.

Copyright © Houghton Mifflin Company. All rights reserved.

Name _____

Graph This Now

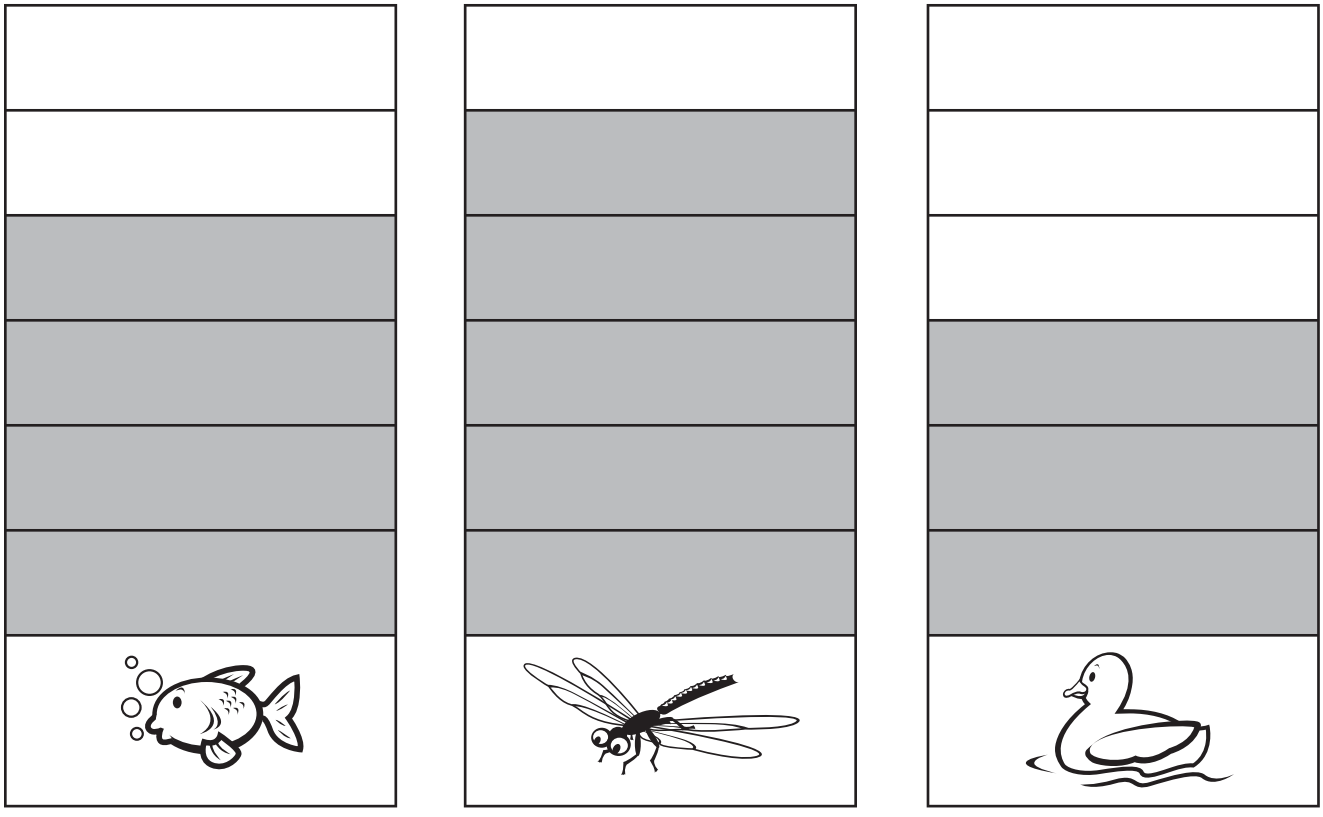

1 2 3

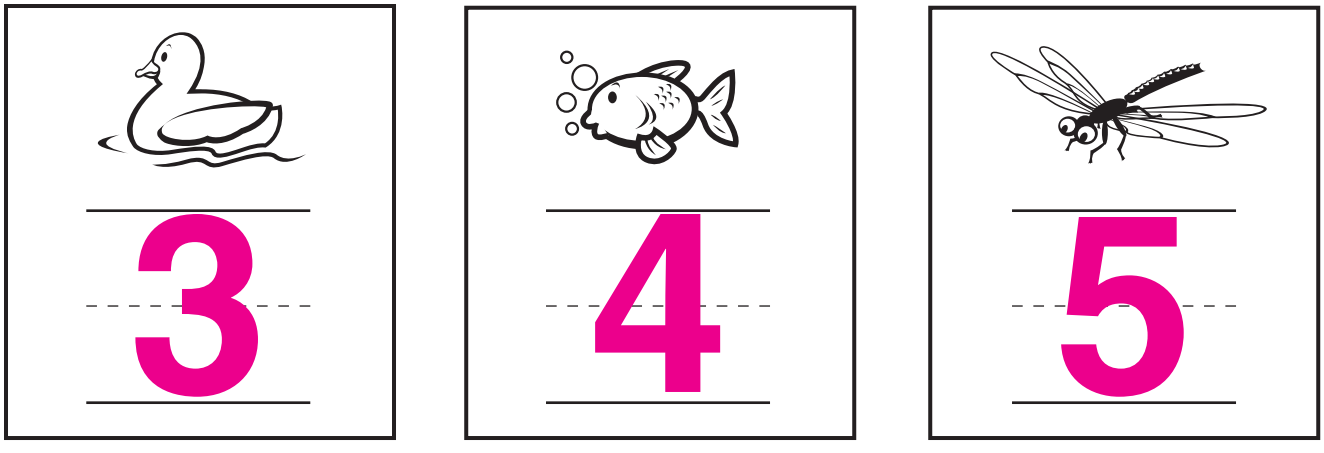

Directions: 1–3 Use the graph. Write the number.

Copyright © Houghton Mifflin Company. All rights reserved.