Name _____

How Many Figures?

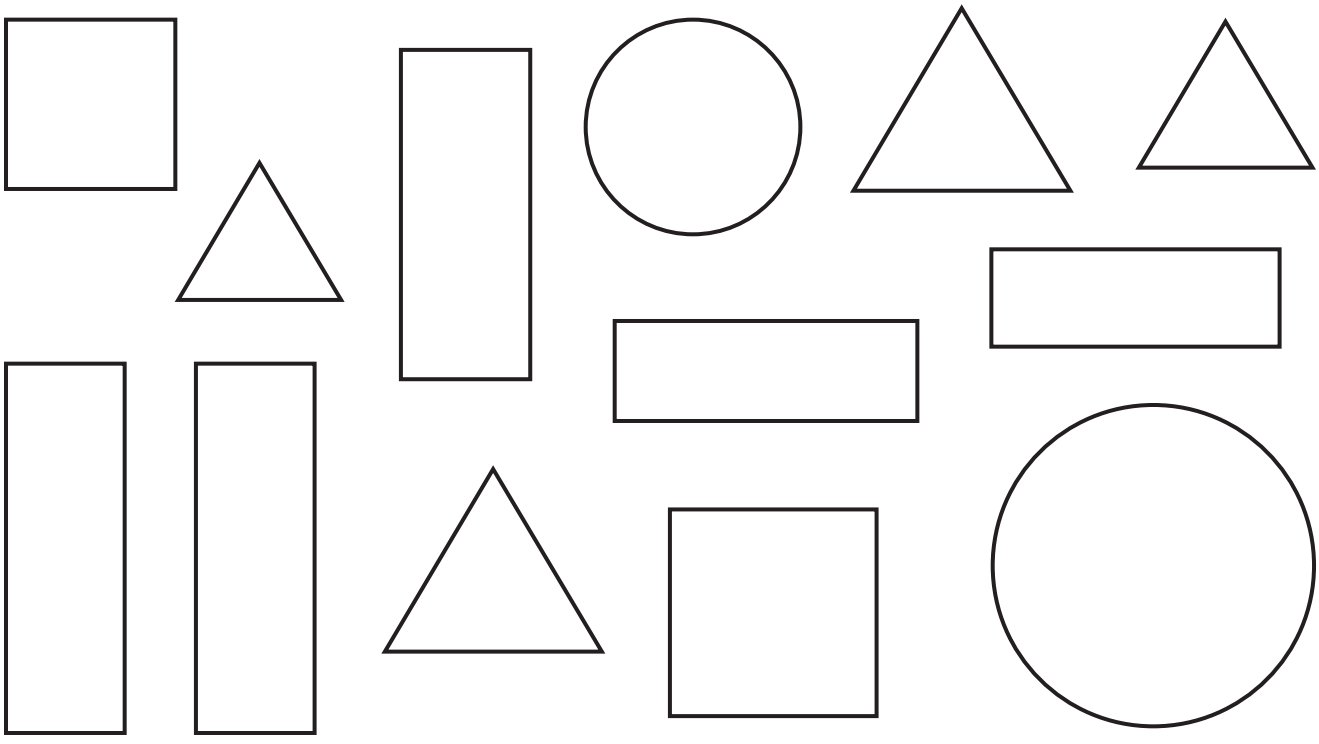

1 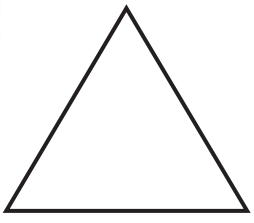 _____

2 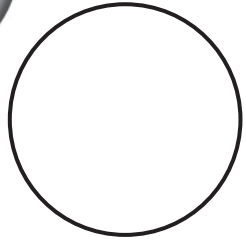 _____

3 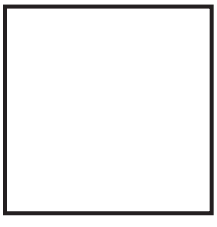 _____

4 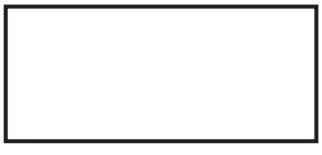 _____

Directions: 1–4 Count the figures. Write the correct number for each figure.

Copyright © Houghton Mifflin Company. All rights reserved.

Name _____

How Many Figures?

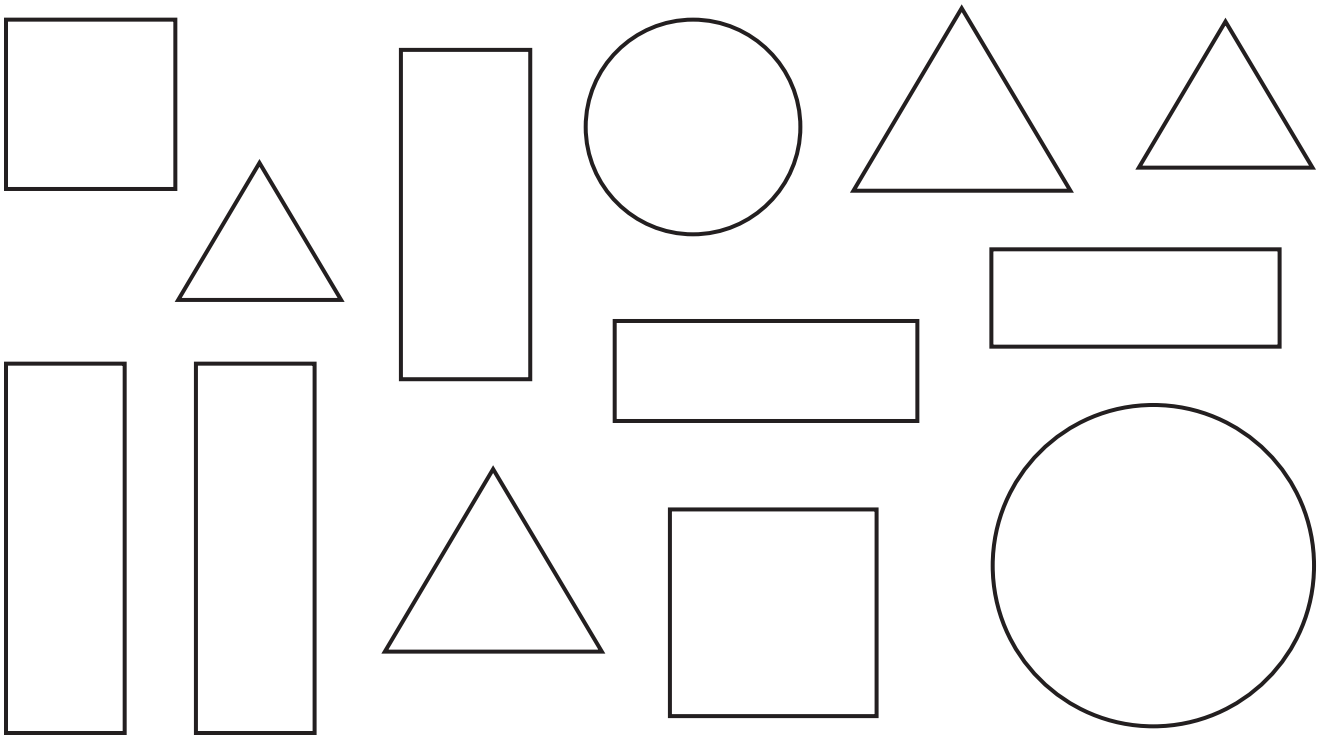

1 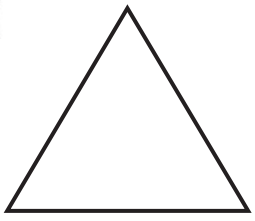 4

2 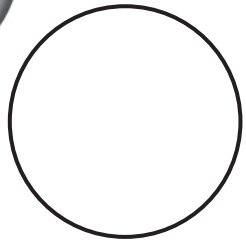 2

3 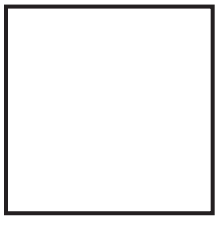 2

4 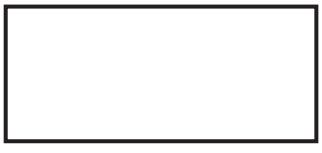 5

Directions: 1–4 Count the figures. Write the correct number for each figure.

Copyright © Houghton Mifflin Company. All rights reserved.