



13 and 14

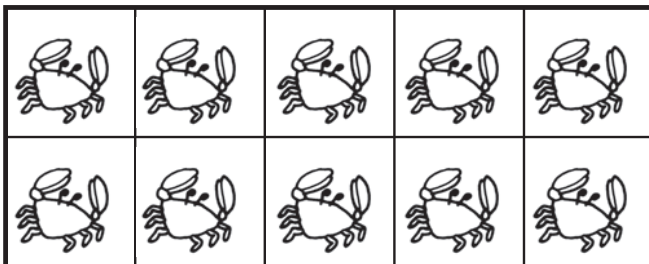
1




2



3





4



Directions: 1–4 Count the number of items. Write the number.


13 and 14

1




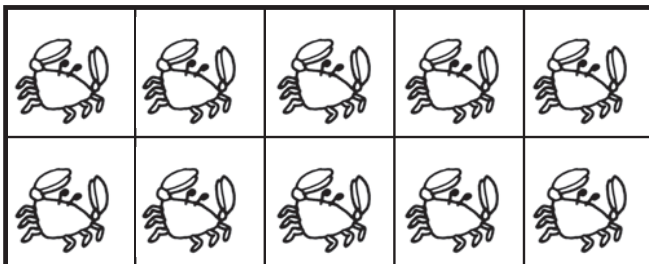
13

2





14

3



14

4



13

Directions: 1–4 Count the number of items. Write the number.