Name _____

11 and 12

1

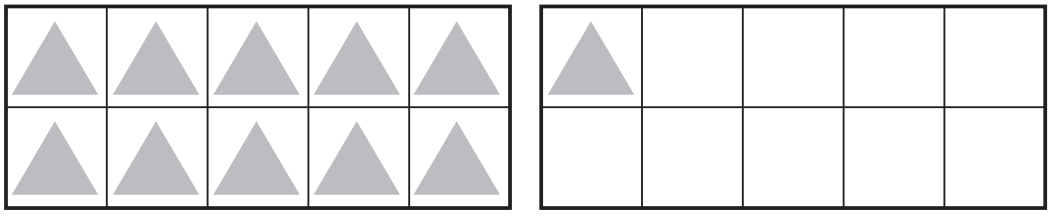

_____

_____

2

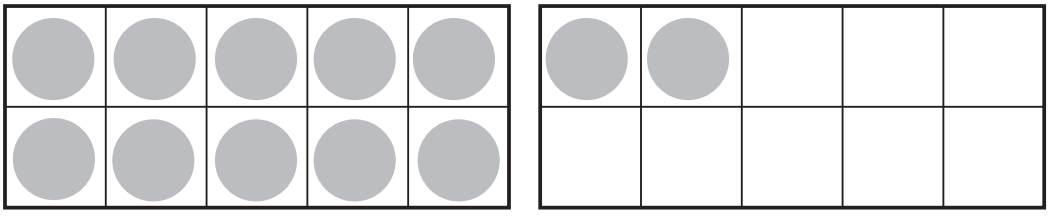

_____

_____

3

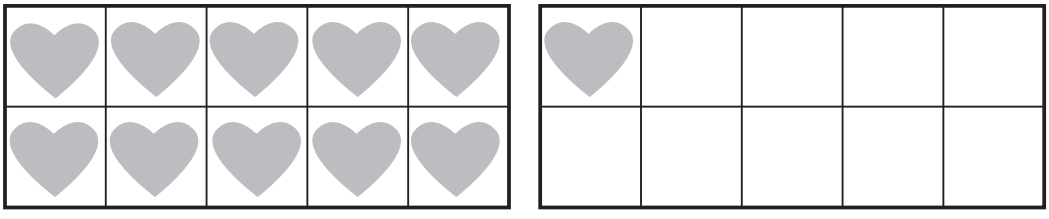

_____

_____

4

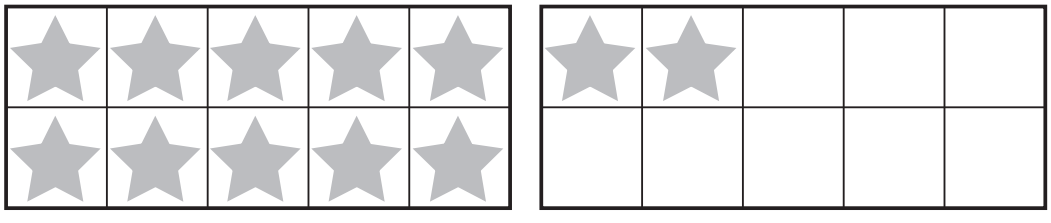

_____

_____

Directions: 1–4 Count the number of items. Write the number.

Copyright © Houghton Mifflin Company. All rights reserved.

Name _____

11 and 12

1

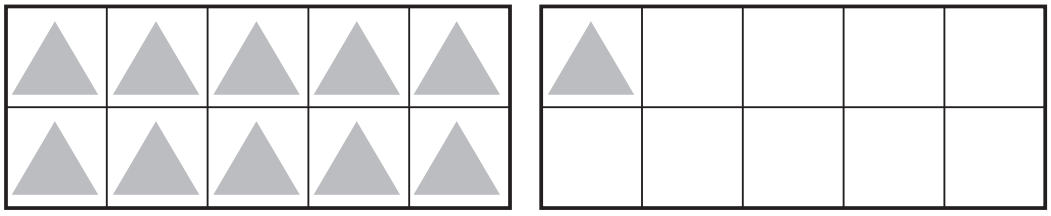

11

2

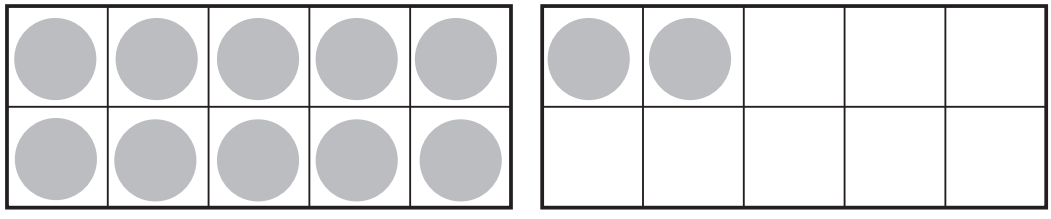

12

3

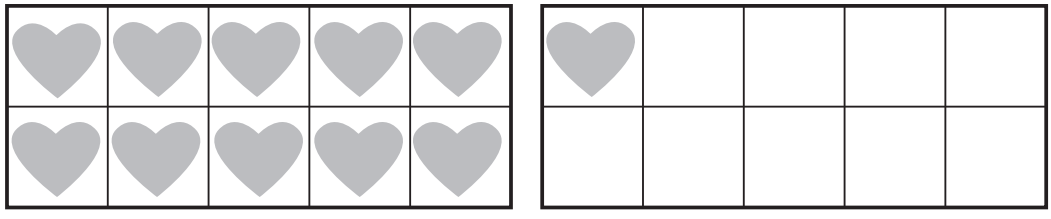

11

4

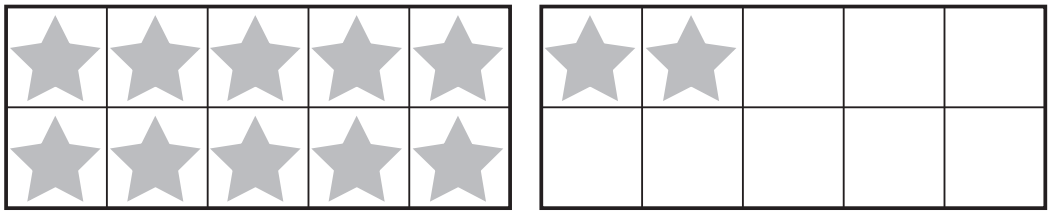

12

Directions: 1–4 Count the number of items. Write the number.

Copyright © Houghton Mifflin Company. All rights reserved.